NAME _____ DATE _____

APPLICATION OF FRACTIONS TO TELL TIME

Construct a paper clock by partitioning a circle into halves and quarters and tell time to the half hour or quarter hour.

Draw the hour and minute hands on the clocks to match the correct time.

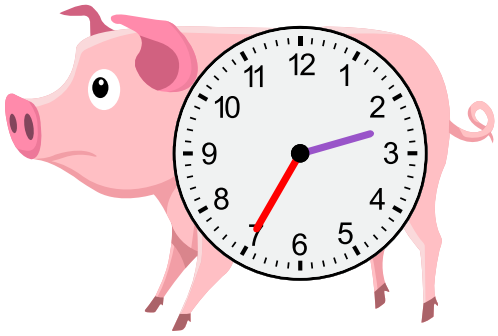

2:35

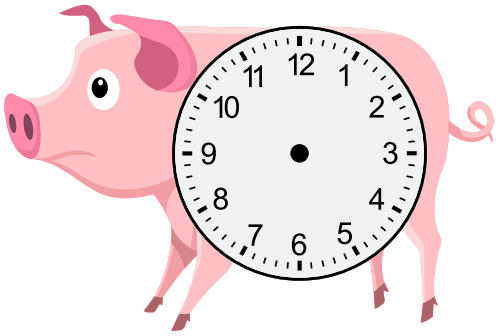

2:45

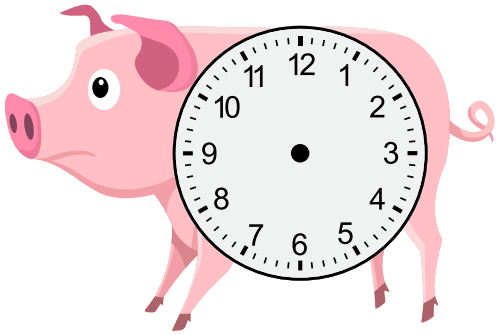

12:55

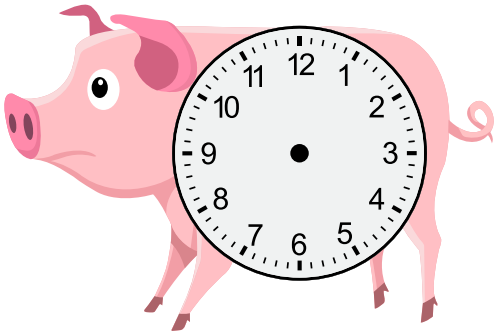

10:50

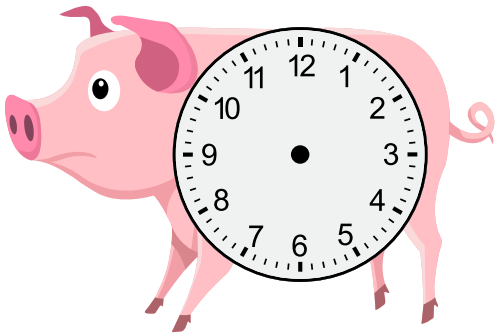

5:25

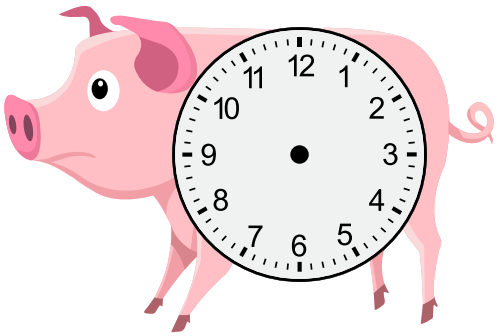

9:35

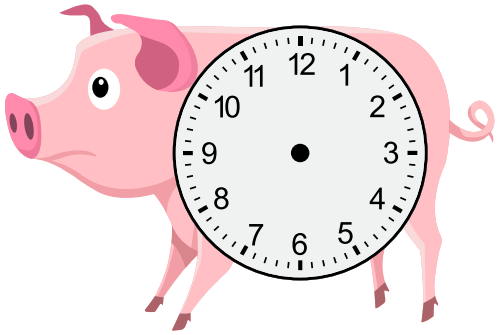

12:25

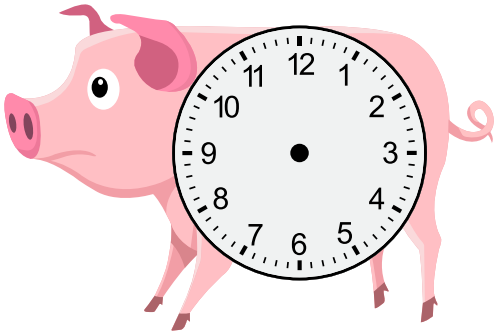

6:30

edubuzzkids.com © 2015. All Rights Reserved.